Malreihe von 10

➢ Male die Perlen der 10er Reihe **gold** an!

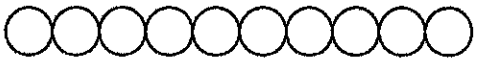

1 · 10 = ___

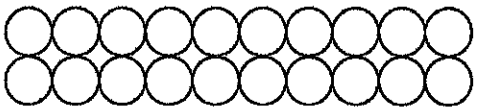

2 · 10 = ___

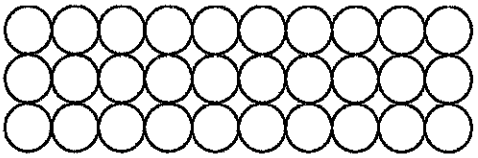

3 · 10 = ___

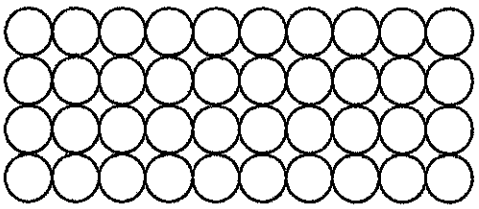

4 · 10 = ___

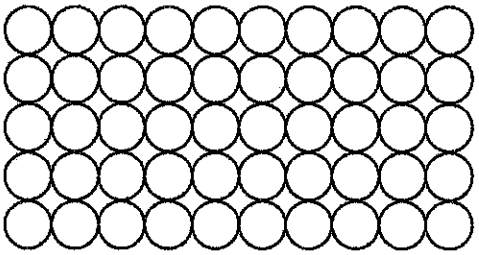

5 · 10 = ___

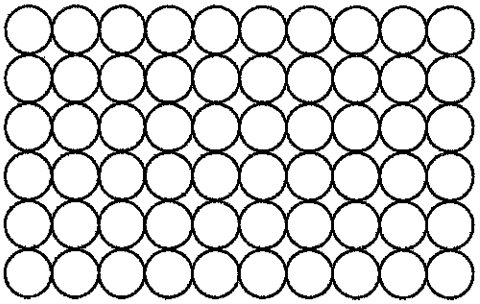

6 · 10 = ___

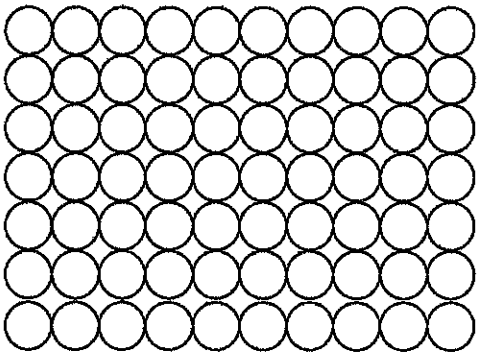

7 · 10 = ___

Bibiana Raykowski

2

Malreihe von 10

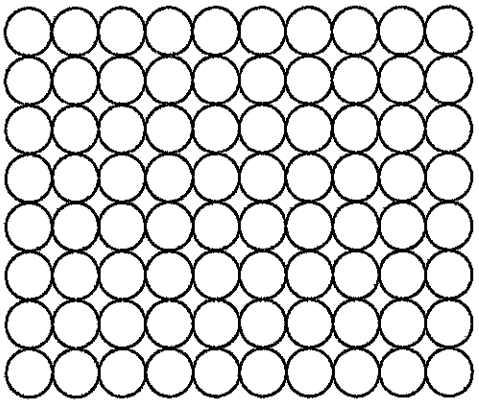

$8 \cdot 10 =$ ___

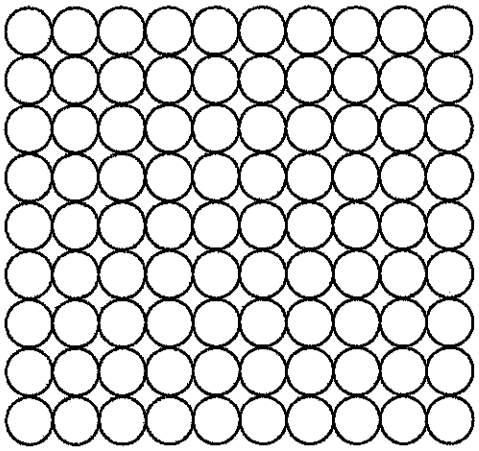

$9 \cdot 10 =$ ___

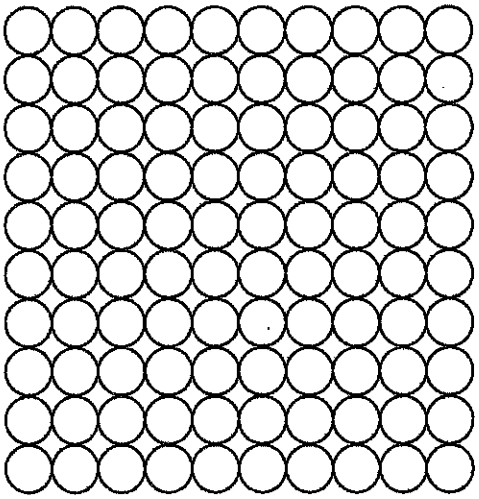

$10 \cdot 10 =$ ___

Bibiana Raykowski

Name: _____

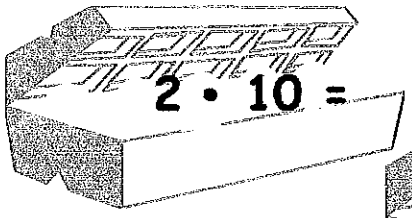

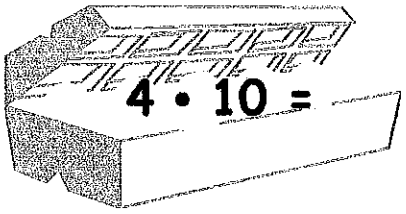

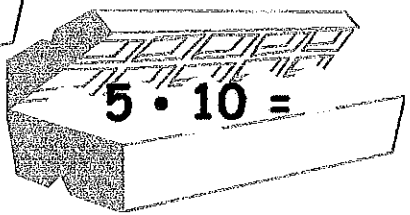

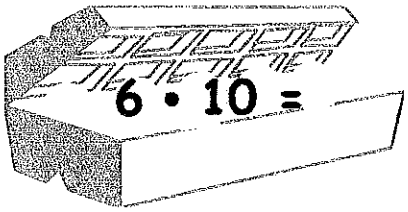

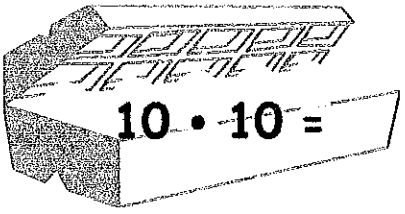

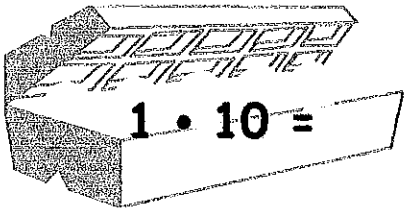

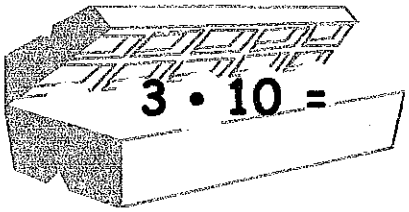

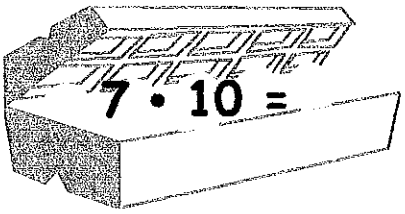

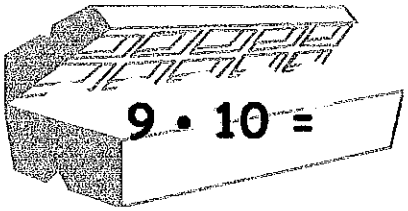

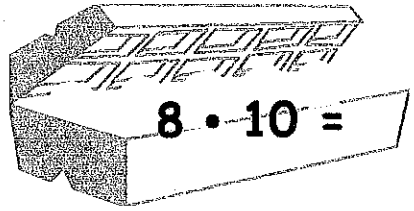

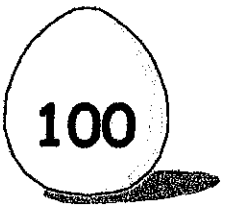

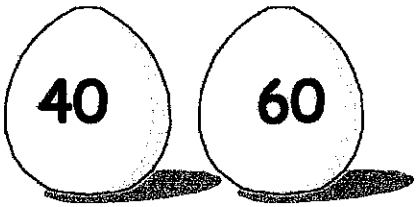

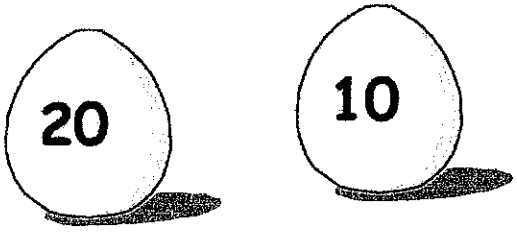

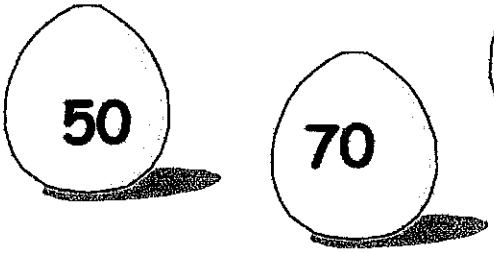

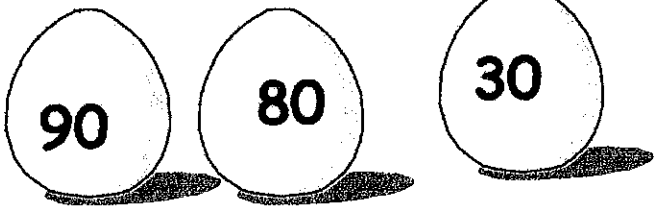

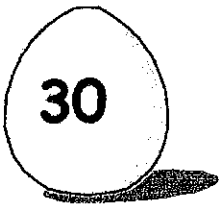

Bemale die Rechnungen und
die richtigen Ergebnisse
mit der gleichen Farbe!

10 in 50	10 in 90	10 in 60
10 in 70	10 in 30	10 in 100
10 in 20	10 in 80	10 in 40

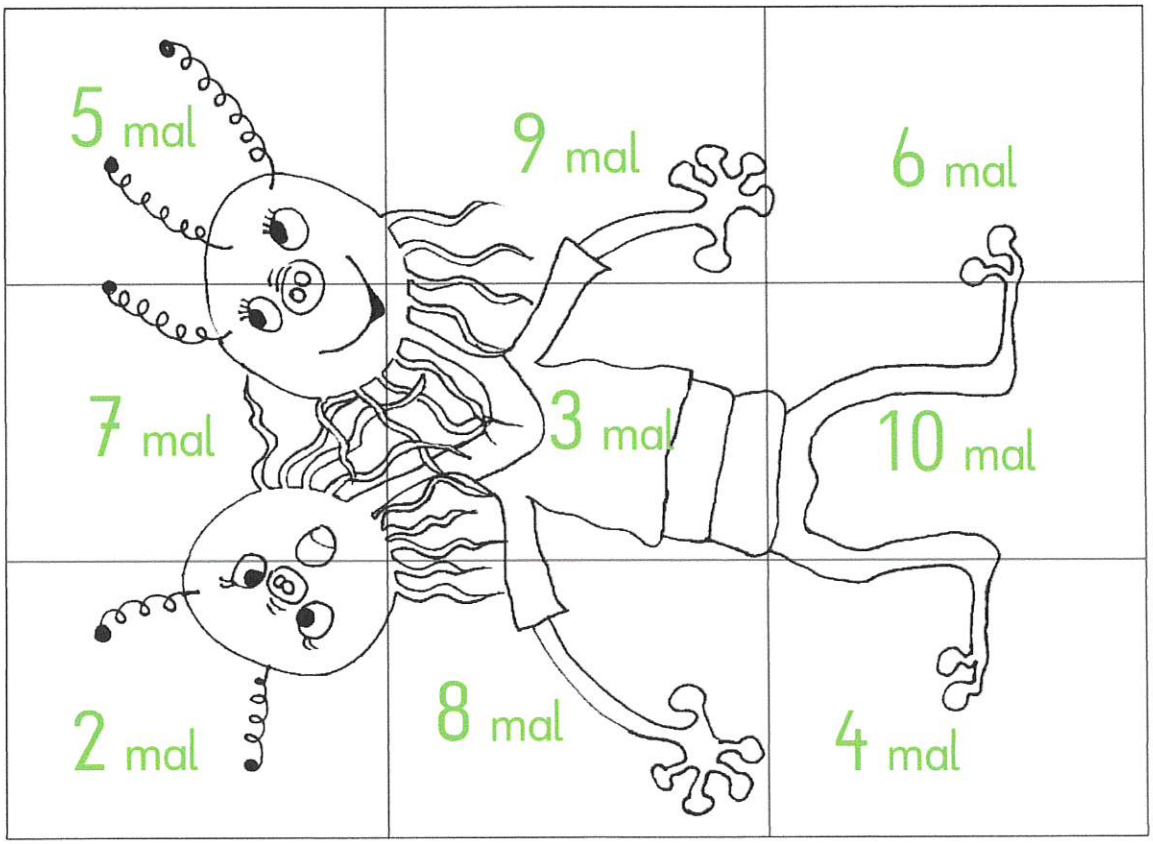